Devant - Derrière

Nom :

Date :

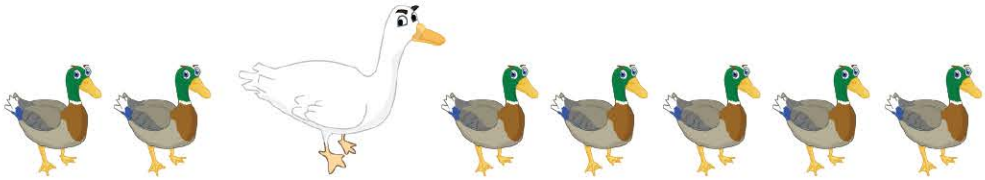

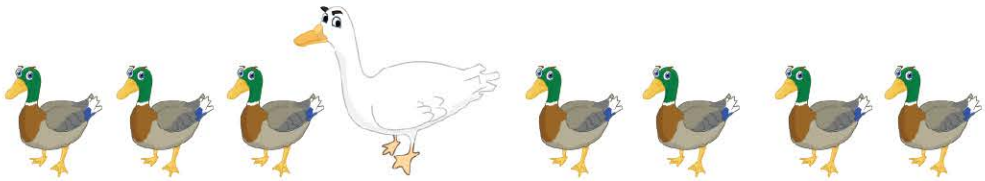

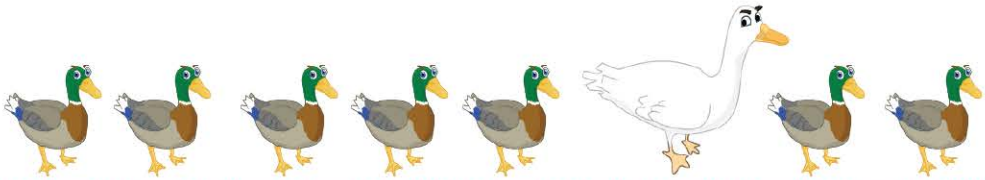

Combien y a-t-il de cannetons derrière maman canne?

2

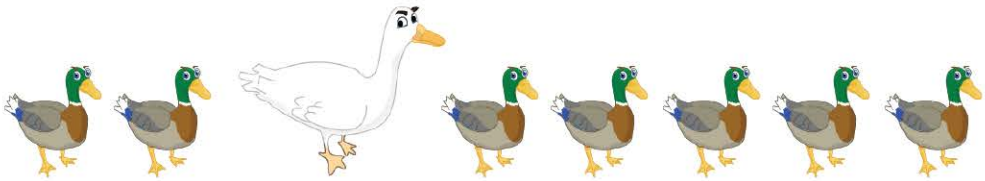

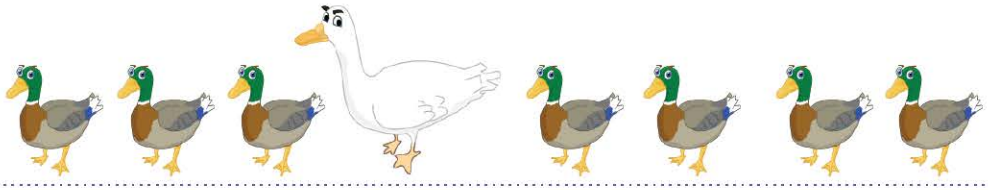

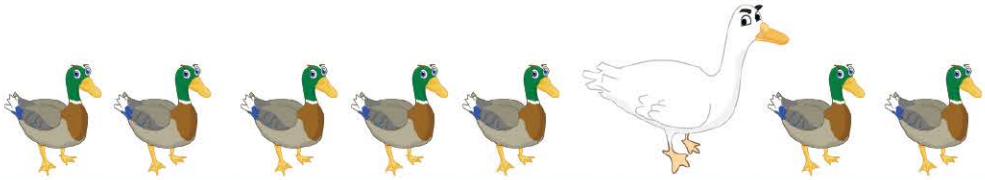

Combien y a-t-il de cannetons devant maman canne?

exercicematernelle.com - Tous droits réservés.